MESTERSIDEN

1

Navn:

2 Tæl og plus.

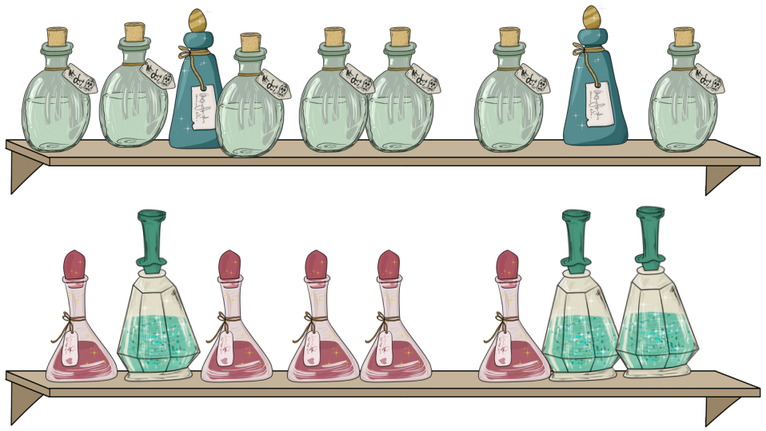

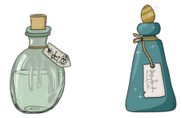

◯ + ◯ = ☐

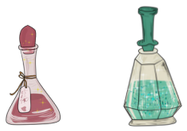

◯ + ◯ = ☐

3 Tegn prikker og regn.

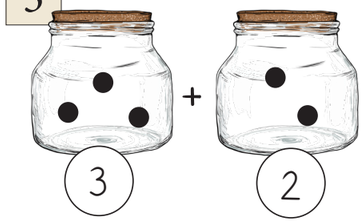

3 + 2 = ☐

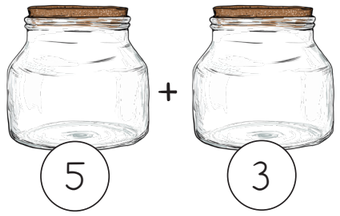

5 + 3 = ☐

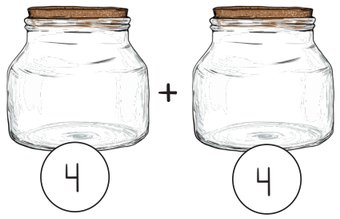

4 + 4 = ☐

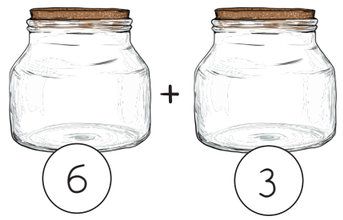

6 + 3 = ☐

4 Hvad giver 8? Løs og sæt streg.

7 + 1 | 3 + 4

4 + 4 | 5 + 3

7 + 2 | 2 + 4

6 + 2 | 4 + 5

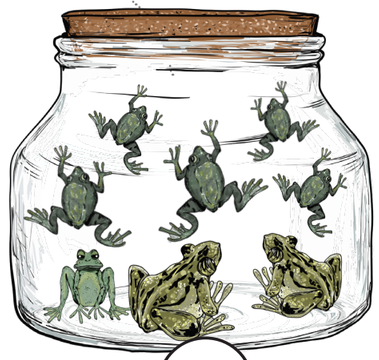

8

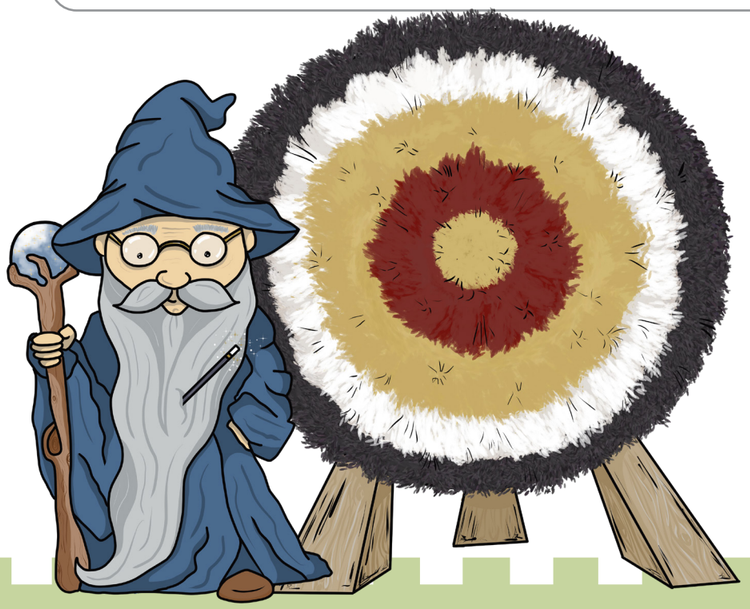

5 Løs regnestykkerne.

2 + 5 = ☐ | 3 + 4 = ☐ | 5 + 5 = ☐

7 + 2 = ☐ | 6 + 2 = ☐ | 4 + 2 = ☐

Evaluering kapitel 6: Plus

Matematikborgen ©Forlagetpingo.dk